Can you still...

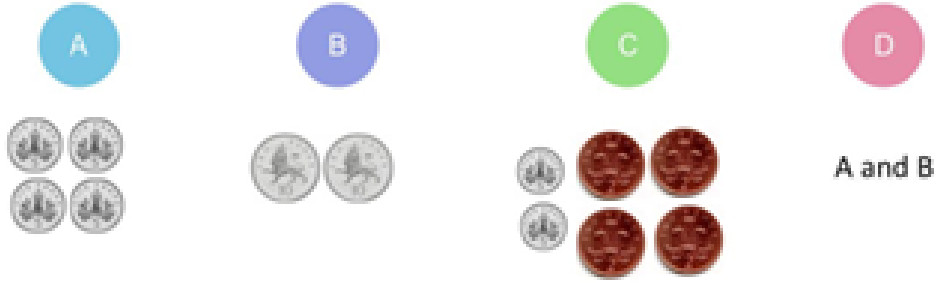

Which set of coins add up to 20p?

WALT: Find different combinations of coins

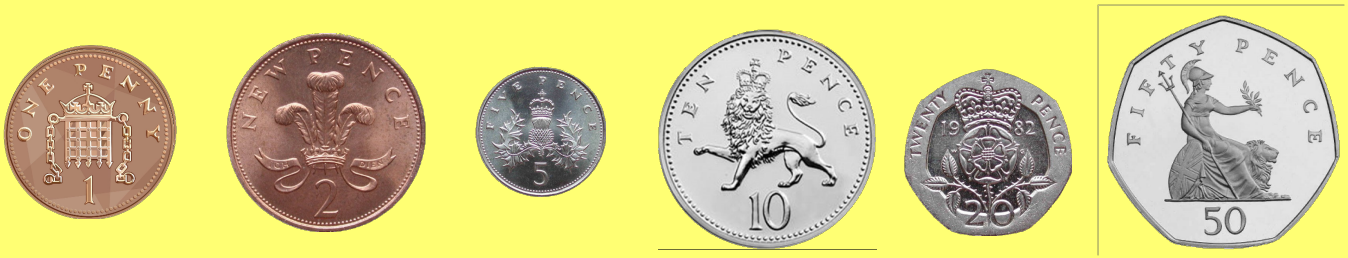

I do

Using these coins, how could we make 5p?

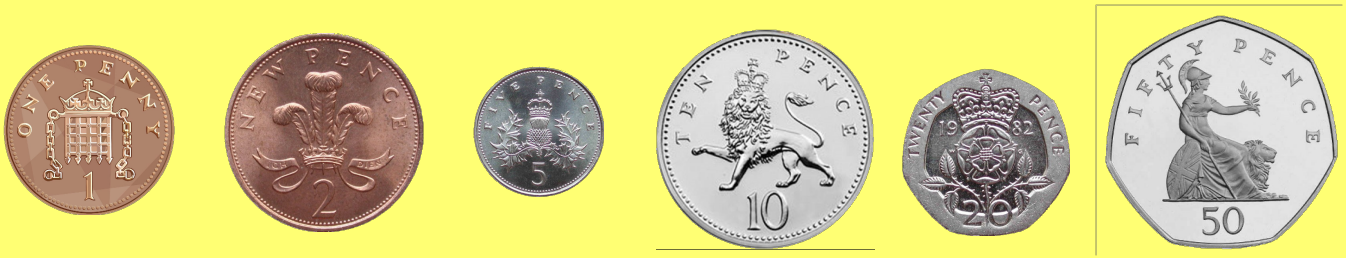

We do

What about 7p?

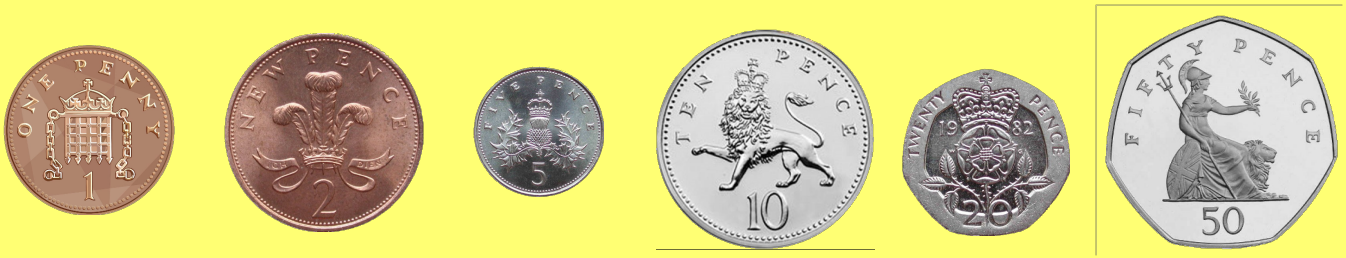

We do

What about 10p?

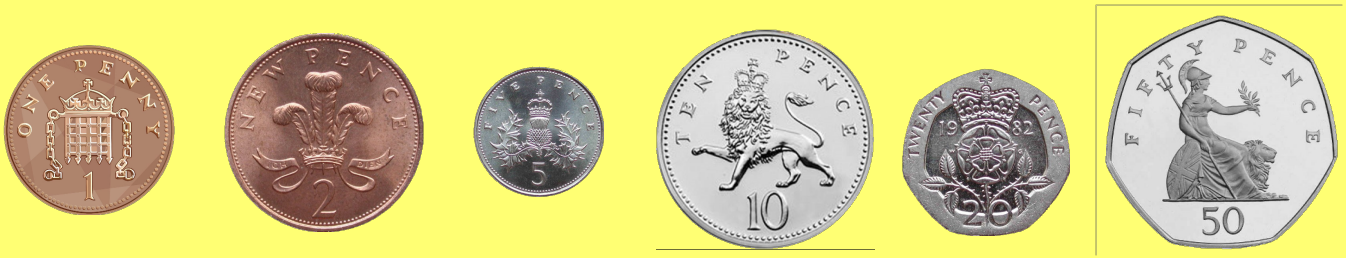

We do

What about 12p?

You do

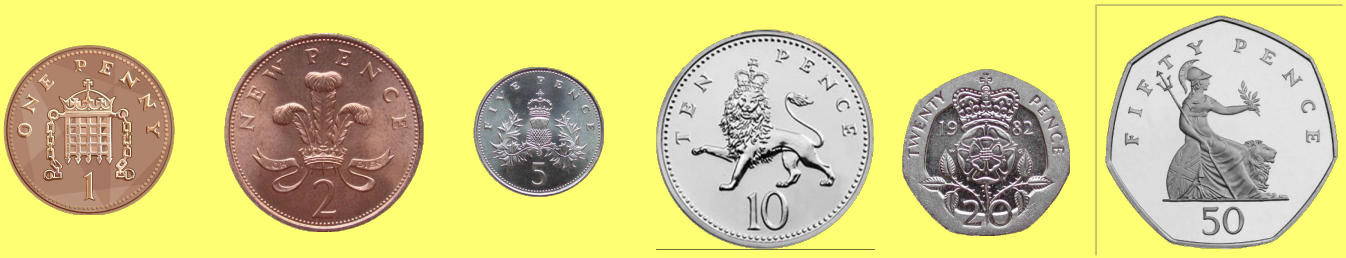

What about 9p?

Match the same amounts.

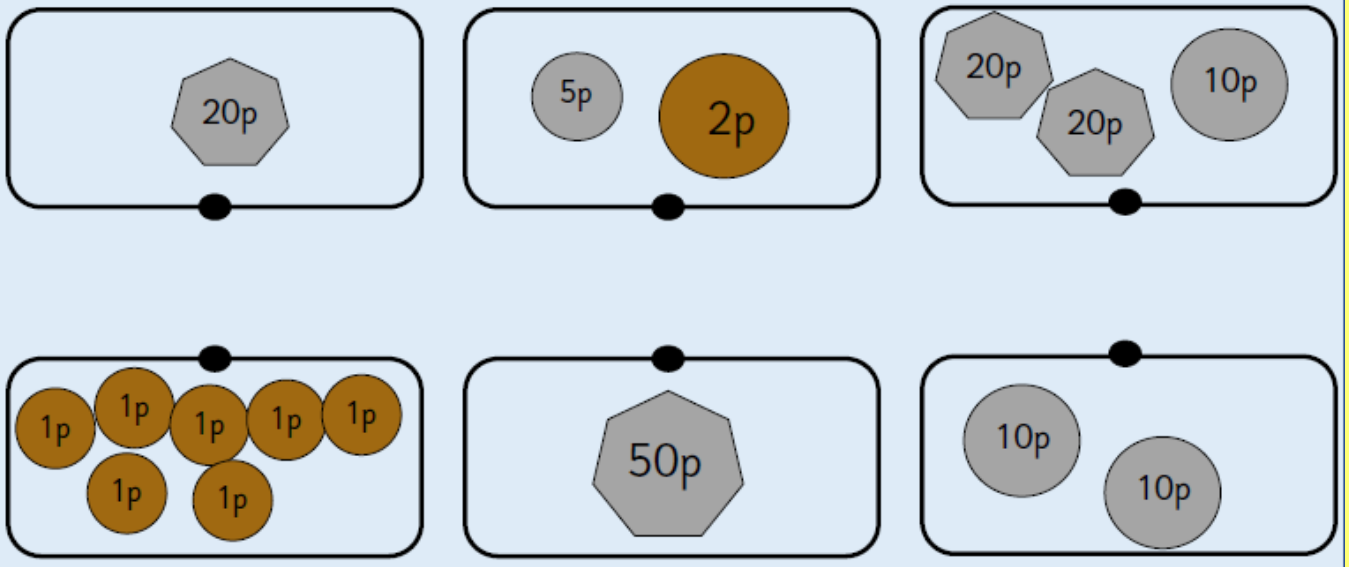

Money

2

In your books, can you find different ways to make the following amounts:

7p

15p

20p

28p

Always, Sometimes or Never?

Jerry says, "The person with the most amount of coins has the most money."

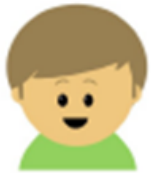

Complete the part whole models.

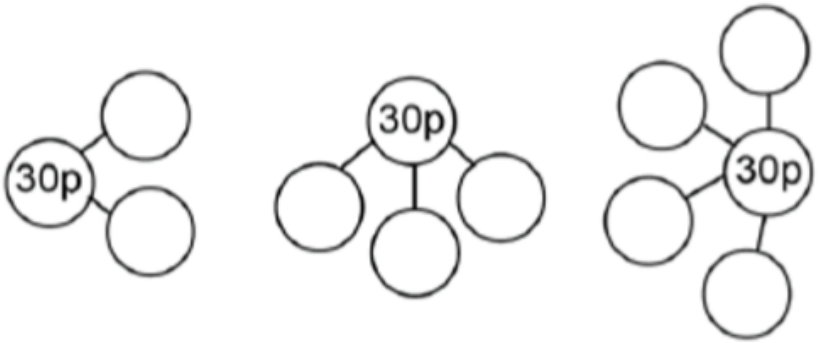

Exit ticket: Show me 2 different ways of making 19p