21.1.20

Write the numbers shown on the ten frame in numerals and words.

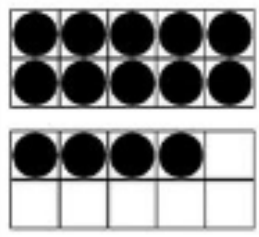

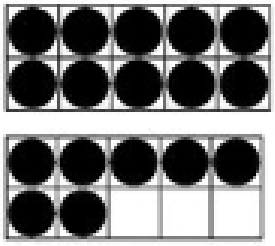

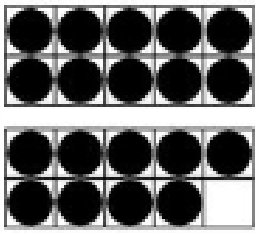

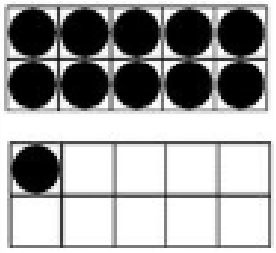

Show fourteen on the tens frame

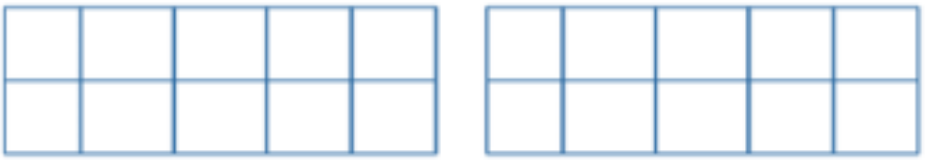

Show sixteen on the tens frame

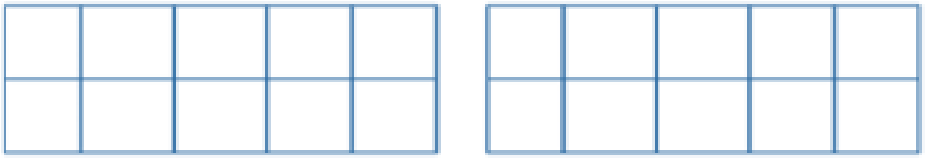

Match the numbers to the words.

seventeen	15
twenty	12
fifteen	17
twelve	20

8b.

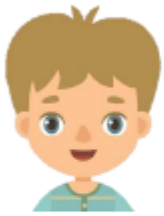

Ben thinks of a number.

My number is between twenty and seventeen.

What could Ben's number be? Give your answer as a number and a word.

GD

PS